Name _____

Practice
2-4

Modeling Addition and Subtraction of Decimals

Add or subtract. Use hundredths grids if necessary.

1.

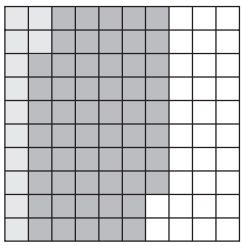

0.12 + 0.56 = _____

2.

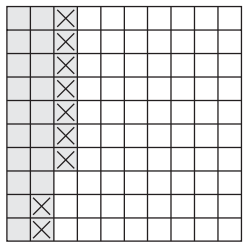

0.27 − 0.09 = _____

3. 0.86 + 0.54 = _____

4. 1.27 + 0.75 = _____

5. 0.93 − 0.25 = _____

6. 1.07 − 0.61 = _____

7. 1.13 − 1.02 = _____

8. 0.28 + 1.96 = _____

9. Is the difference of 1.45 − 0.12 less than or greater than 1? _____

10. A bottle of nail polish holds 0.8 ounce. A bottle of perfume holds 0.45 ounce. How many more ounces does a bottle of nail polish hold? _____

11. Add: 1.18 + 1.86

A 2.04 **B** 2.94 **C** 3.04 **D** 3.14

12. **Writing to Explain** Explain how to use hundredths grids to subtract 1.65 − 0.98.

_____

_____

_____

Copyright © Pearson Education, Inc., or its affiliates. All Rights Reserved.